Notation Exercise

With Answers!

Identify each note with a specific letter name. Circle ALL notes that represent middle C. Observe clefs!

1.

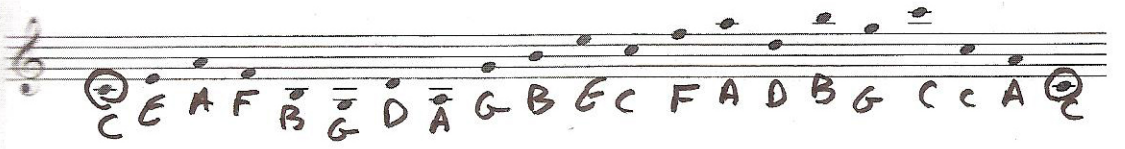

2.

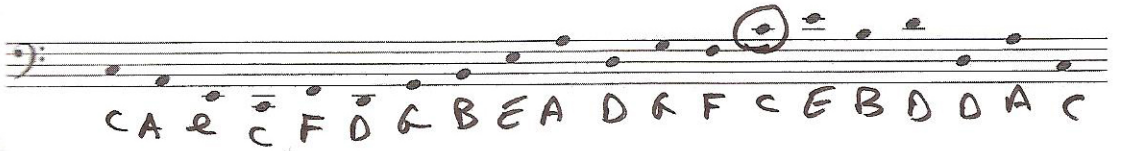

3.

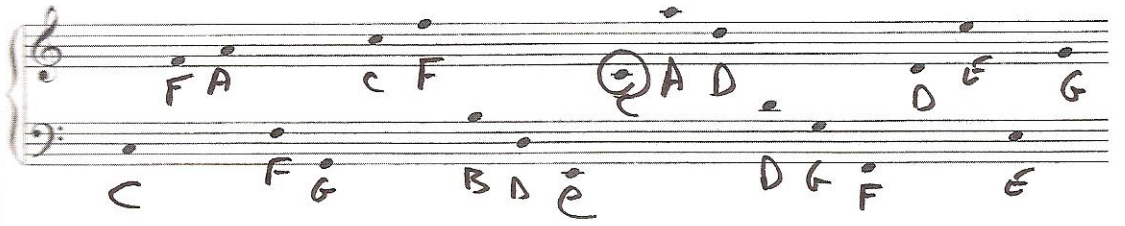

4.

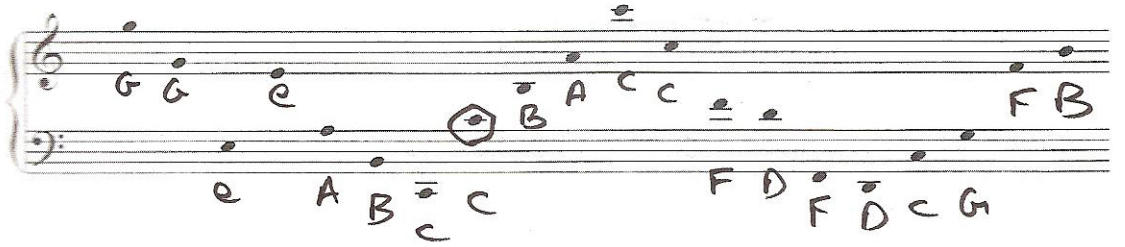

Identify the requested notes on the piano keyboard. Octave designations can be ignored for now.

Middle C (c') is given for you on each of the following keyboards.

1.

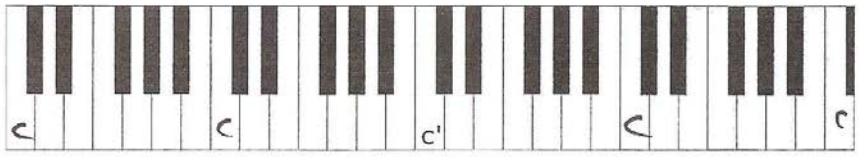

Write in all other Cs, [redacted].

2.

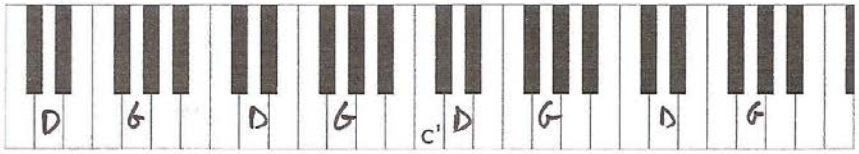

Write in all Ds and Gs [redacted]

3.

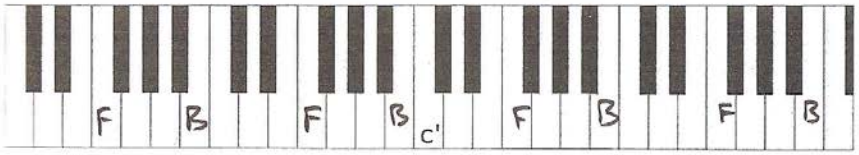

Write in all Fs and Bs [redacted].

4.

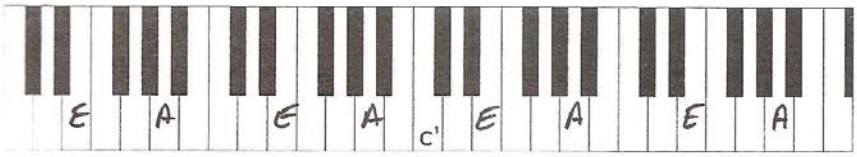

Write in all As and Es [redacted].